Name: _____ Date: _____

MEASURING MAMMOTHS

Measure the lengths of the sides to find the perimeter of each shape.

Count the number of squares to find the area of each shape.

1.

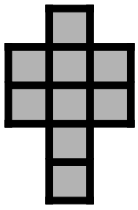

SHOVEL

Perimeter:_____

Area:_____

2.

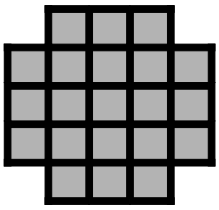

COMPASS

Perimeter:_____

Area:_____

3.

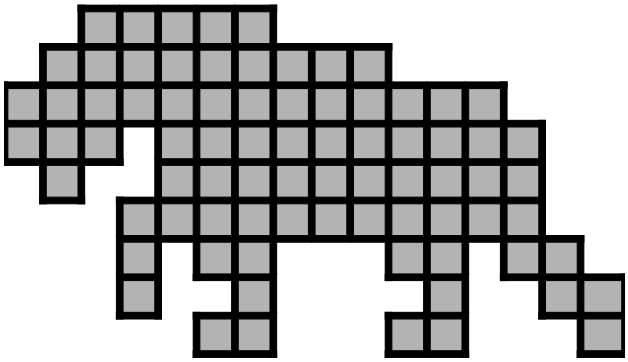

SMILODON

Perimeter: _____ Area: _____

4.

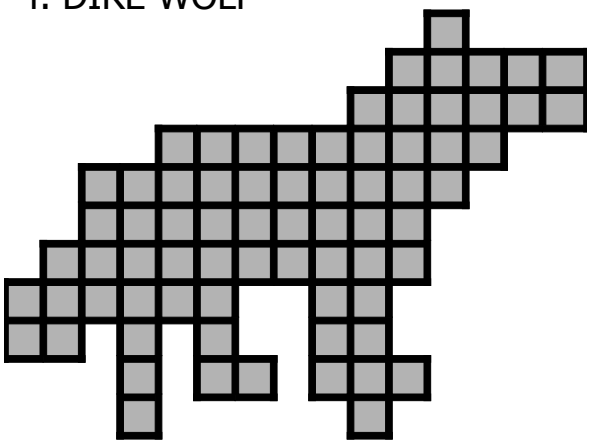

DIRE WOLF

Perimeter: _____ Area: _____

5.

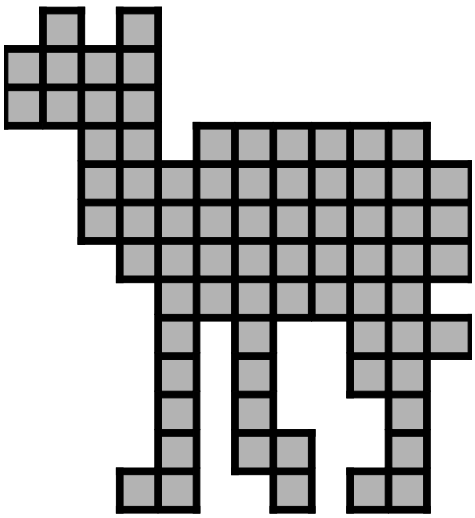

CAMELOPS

Perimeter: _____ Area: _____

BONUS—COLUMBIAN MAMMOTH

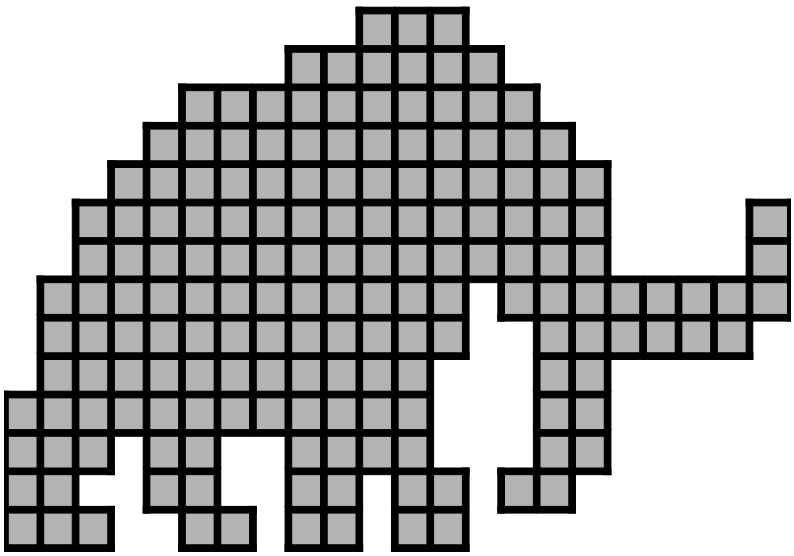

Perimeter: _____ Area: _____

Permission for reproduction of this material by classroom teachers for classroom use only, not commercial resale, is granted.
Designed by Dava Butler for the Waco Mammoth Site, October 2013.